Cambridge International AS & A Level

Cambridge International Examinations
Cambridge International Advanced Subsidiary and Advanced Level

GEOGRAPHY **9696/11**

Paper 1 Core Geography **October/November 2017**

INSERT

3 hours

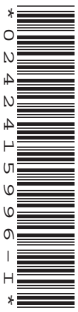

READ THESE INSTRUCTIONS FIRST

This Insert contains the Figures and the Photograph referred to in the questions.

This document consists of **8** printed pages.

DC (NF/CGW) 136798/3
© UCLES 2017

CAMBRIDGE International Examinations

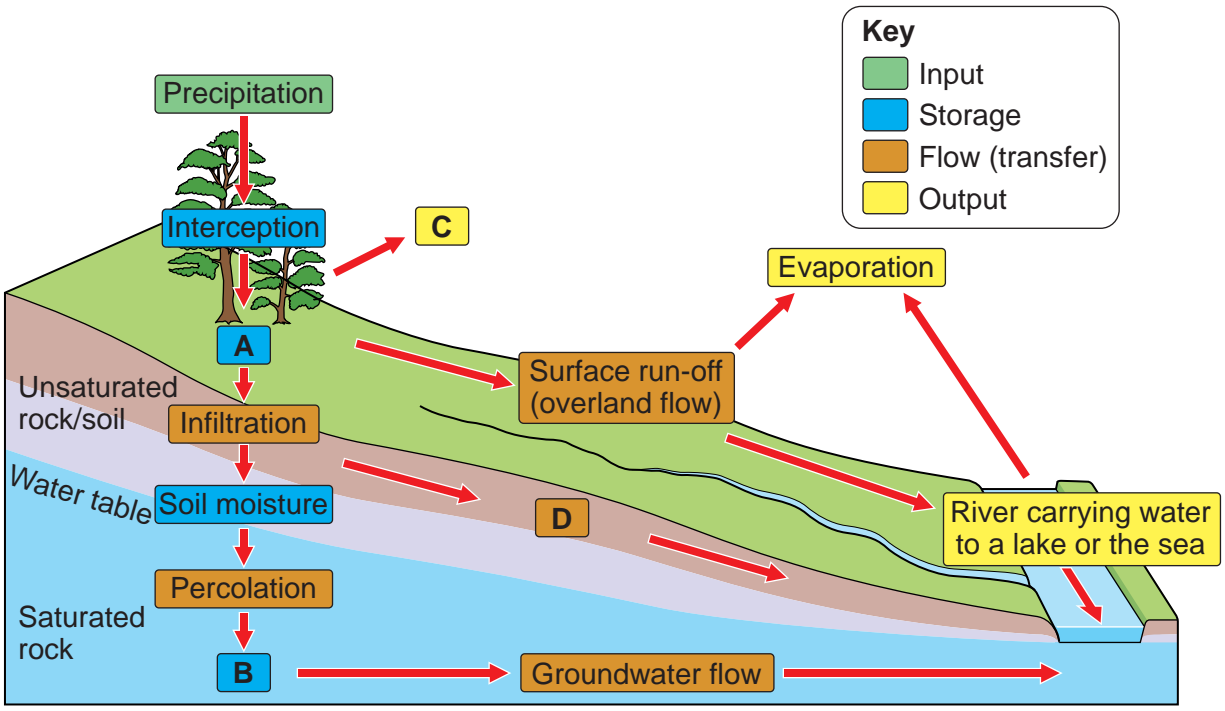

Fig. 1 for Question 1

Components of the drainage basin hydrological system

© UCLES 2017

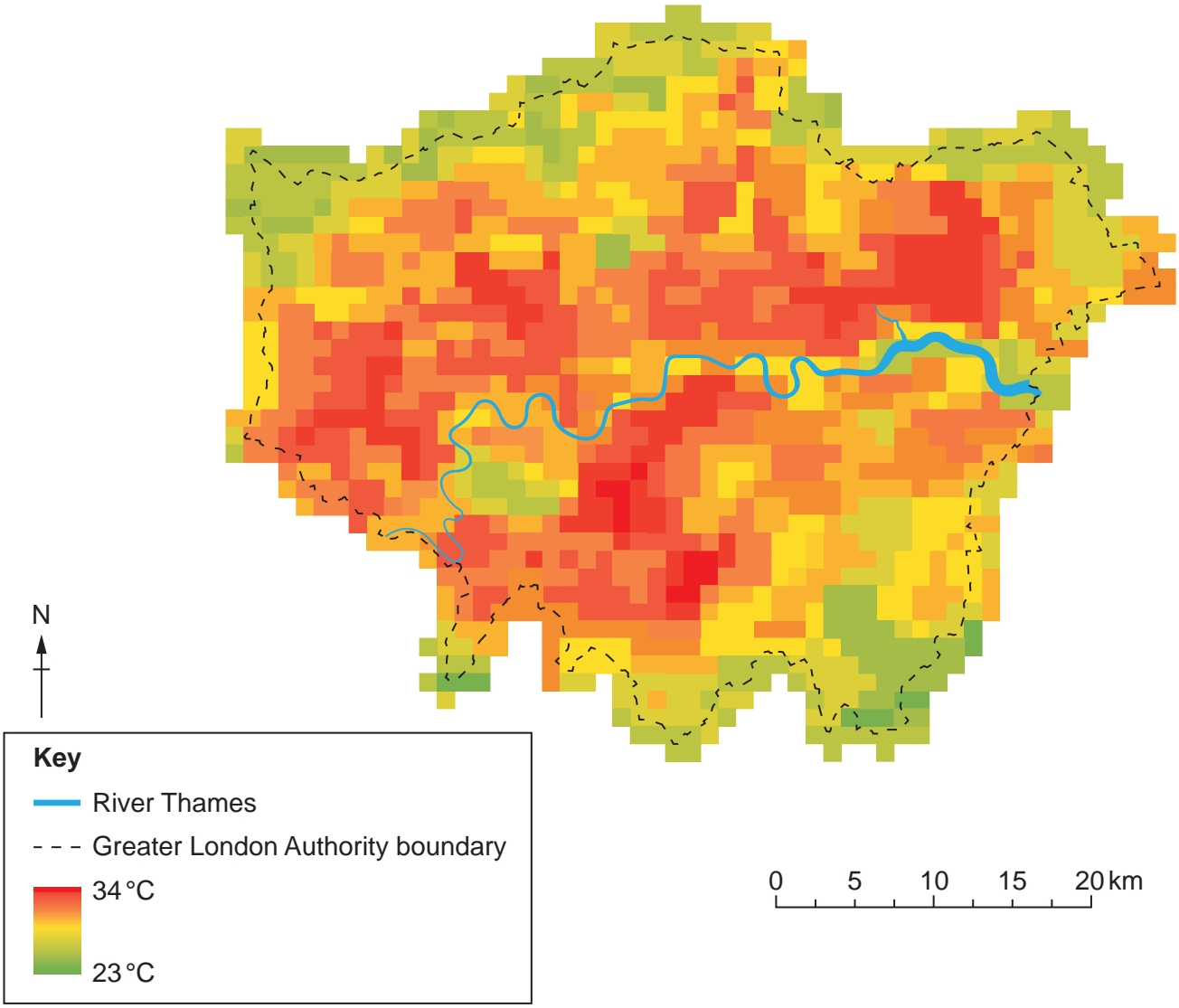

Fig. 2 for Question 2

The pattern of daytime temperatures for Greater London, UK, 8 August 2003

Photograph A for Question 3

A type of mass movement

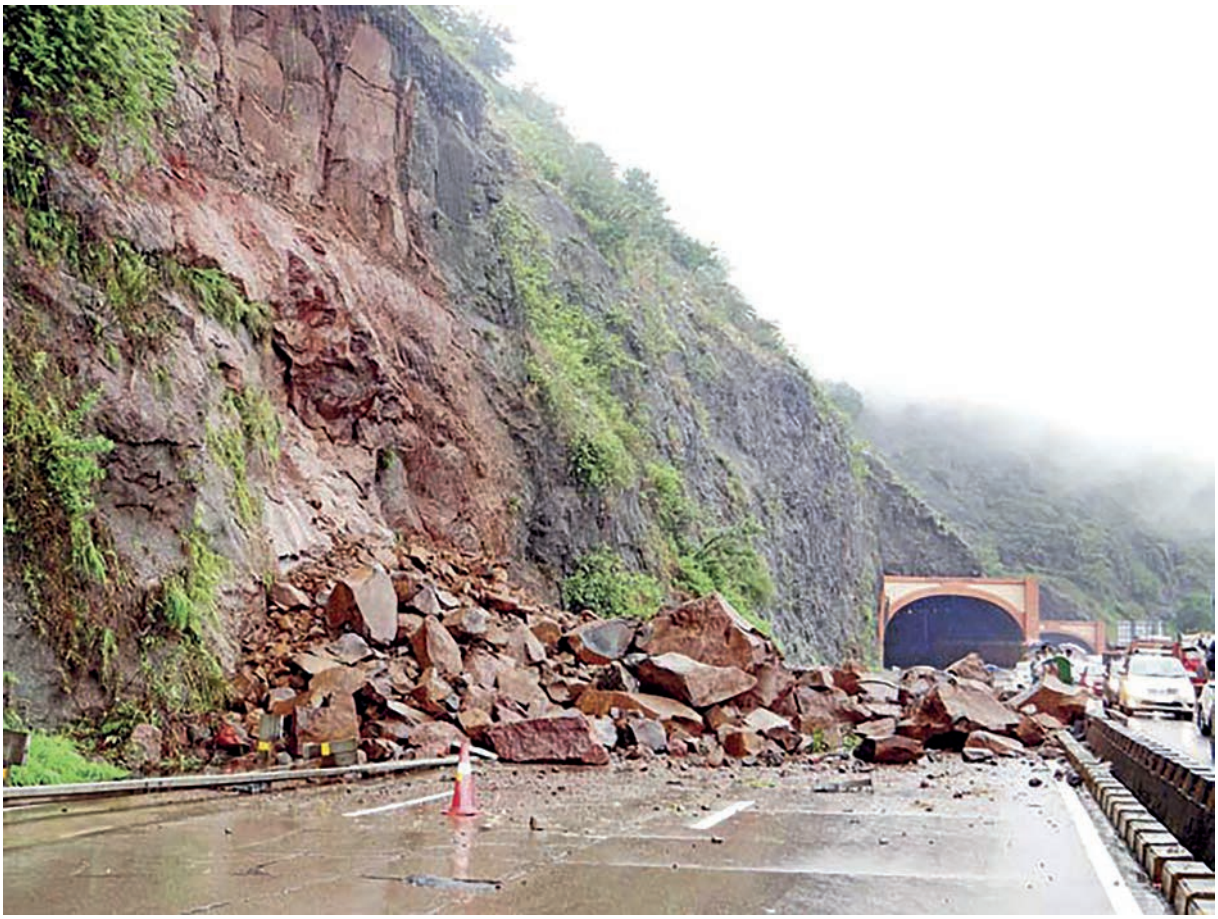

Figs. 3A and 3B for Question 4

Age/sex pyramids for India, a country in South Asia, in 2001 and predicted for 2026

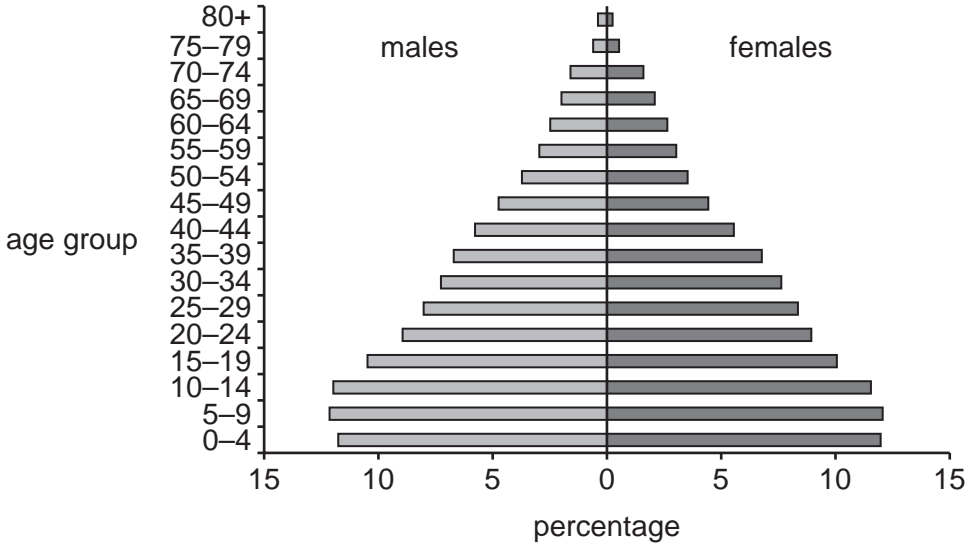

Fig. 3A

2001

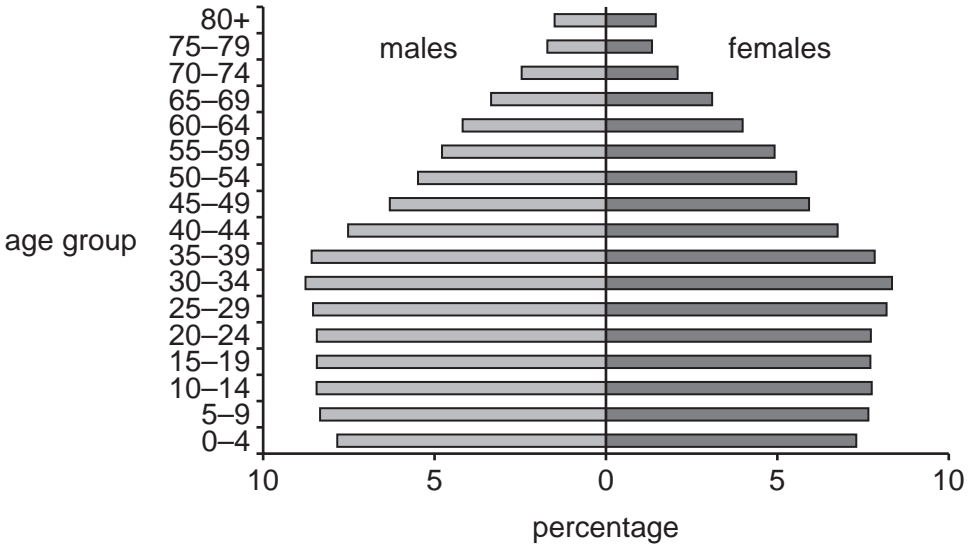

Fig. 3B

2026

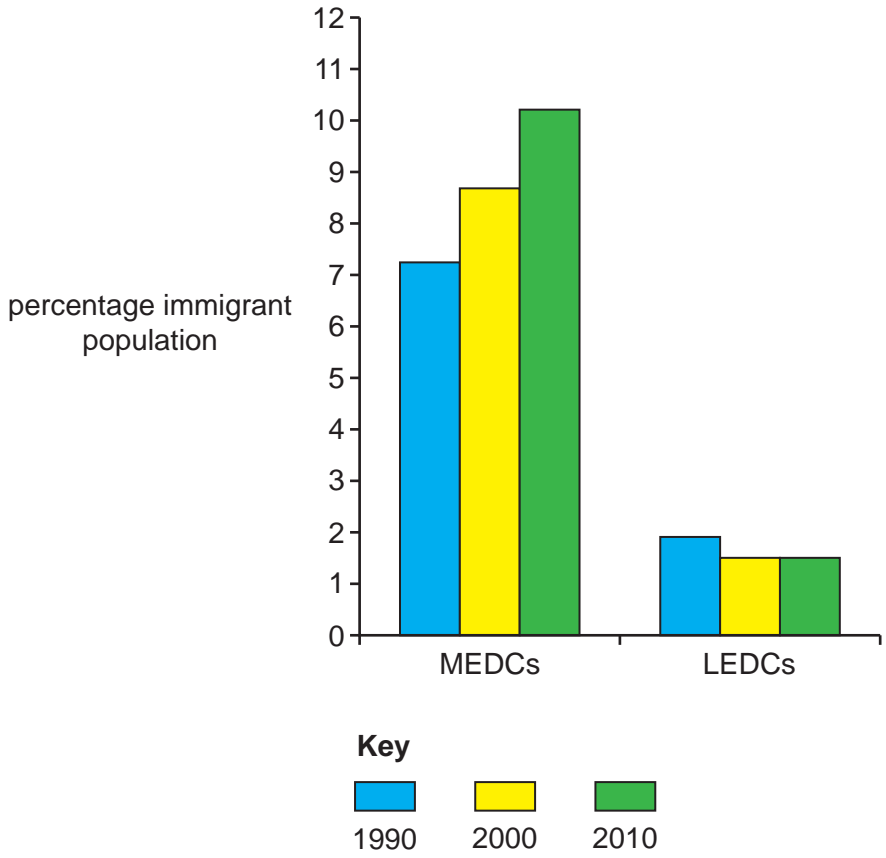

Fig. 4 for Question 5

Percentage immigrant population in MEDCs and LEDCs in 1990, 2000 and 2010

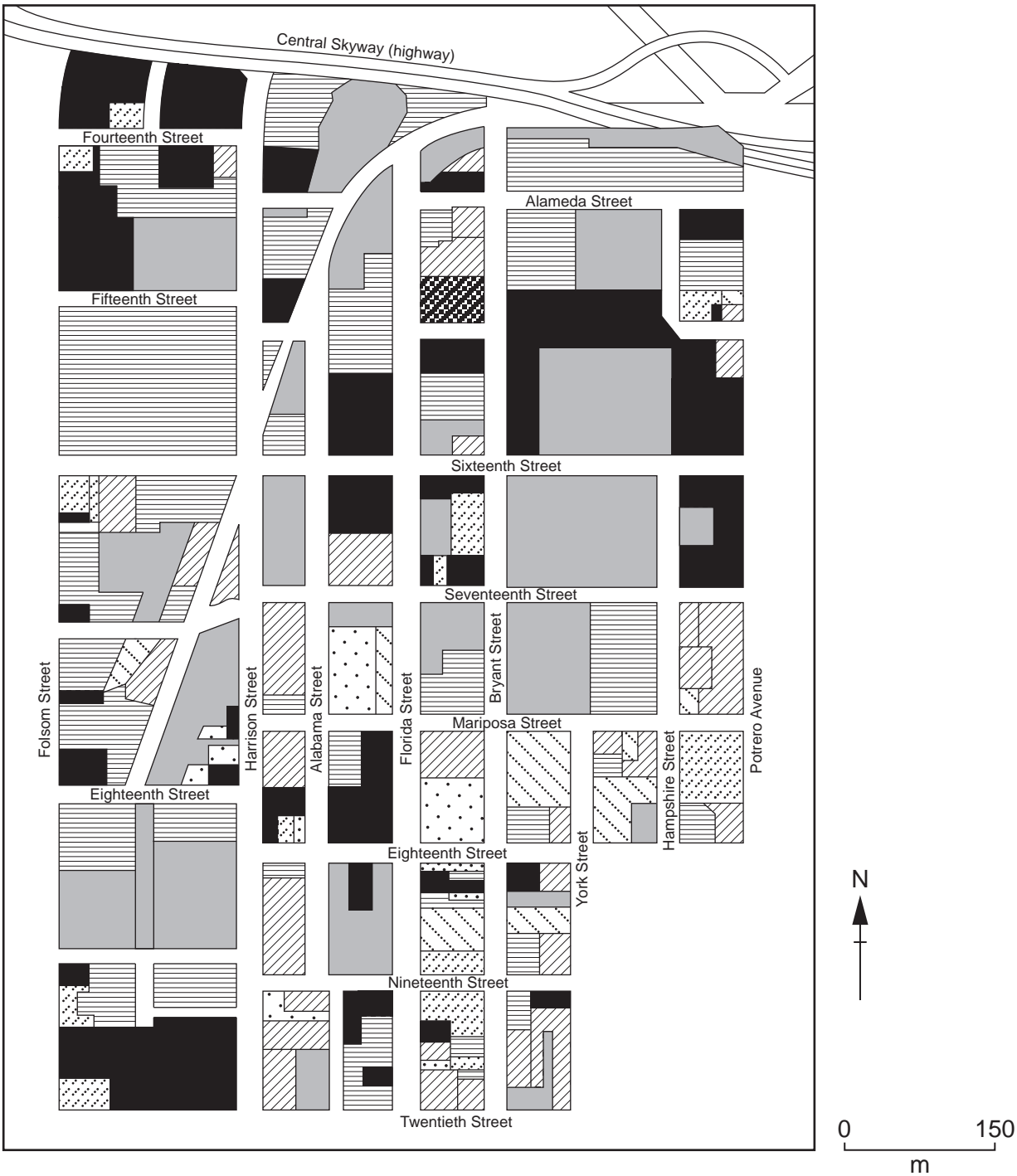

Fig. 5 for Question 6

An area of urban renewal on the eastern edge of the CBD, San Francisco, USA

Key

- multiple use
- manufacturing industry
- commercial
- media and arts
- housing
- residential apartments
- vacant/parking/storage

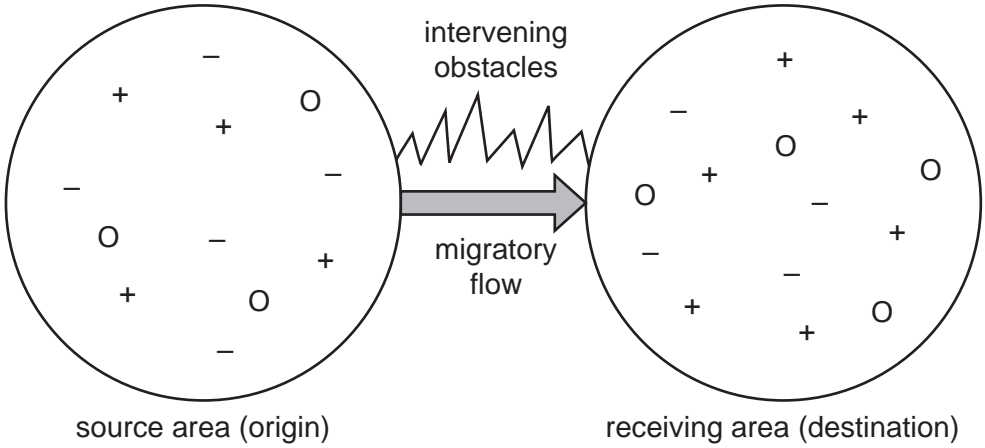

Fig. 6 for Question 11

A model of migration

Key

+	positive factor
–	negative factor
O	neutral factor

Permission to reproduce items where third-party owned material protected by copyright is included has been sought and cleared where possible. Every reasonable effort has been made by the publisher (UCLES) to trace copyright holders, but if any items requiring clearance have unwittingly been included, the publisher will be pleased to make amends at the earliest possible opportunity.

To avoid the issue of disclosure of answer-related information to candidates, all copyright acknowledgements are reproduced online in the Cambridge International Examinations Copyright Acknowledgements Booklet. This is produced for each series of examinations and is freely available to download at www.cie.org.uk after the live examination series.

Cambridge International Examinations is part of the Cambridge Assessment Group. Cambridge Assessment is the brand name of University of Cambridge Local Examinations Syndicate (UCLES), which is itself a department of the University of Cambridge.

© UCLES 2017